Name _____ Class _____

7-3: Triangles Worksheet

Classify the following triangles by angles and sides.

Triangle	By Angles	By Sides
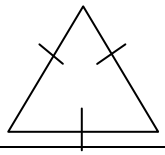	**1.**	**2.**
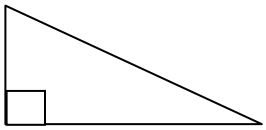	**3.**	**4.**
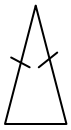	**5.**	**6.**
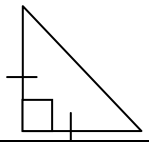	**7.**	**8.**
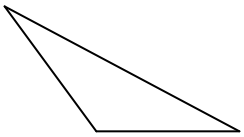	**9.**	**10.**
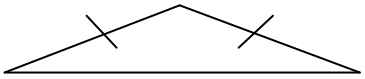	**11.**	**12.**

Find the missing angle measures.

13.

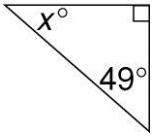

14.

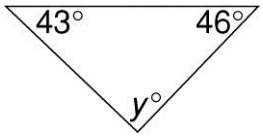

15.

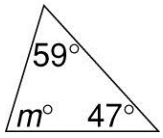

16.

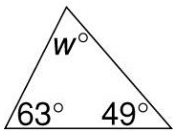

17.

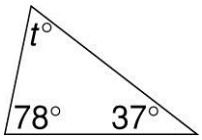

18.

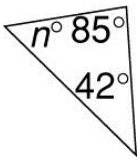

19.

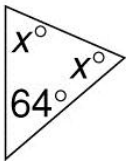

20.

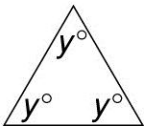

21.

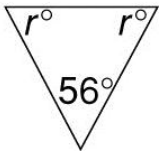